SHAPES

Get to know your shapes!

Name **Date**

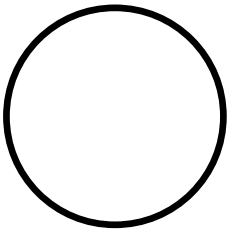

Circle
0 Sides
0 Corners

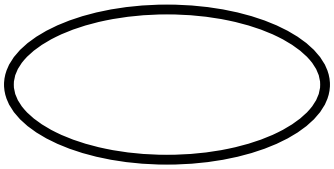

Oval
0 Sides
0 Corners

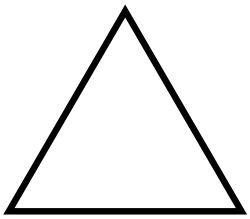

Triangle
3 Sides
3 Corners

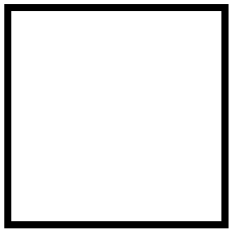

Square
4 Sides
4 Corners

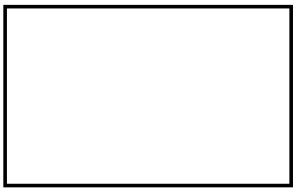

Rectangle
4 Sides
4 Corners

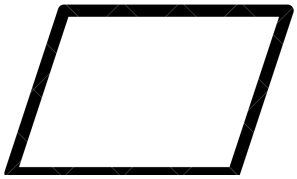

Parallelogram
4 Sides
4 Corners

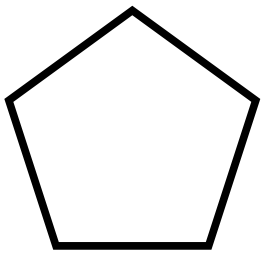

Pentagon
5 Sides
5 Corners

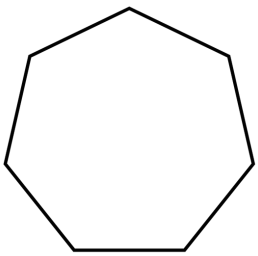

Heptagon
7 Sides
7 Corners

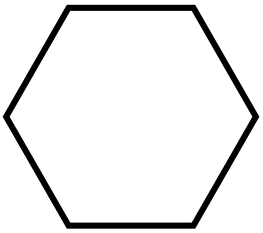

Hexagon
6 Sides
6 Corners

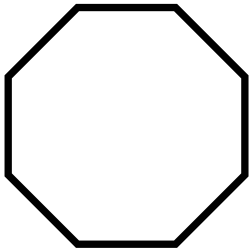

Octagon
8 Sides
8 Corners

SHAPES

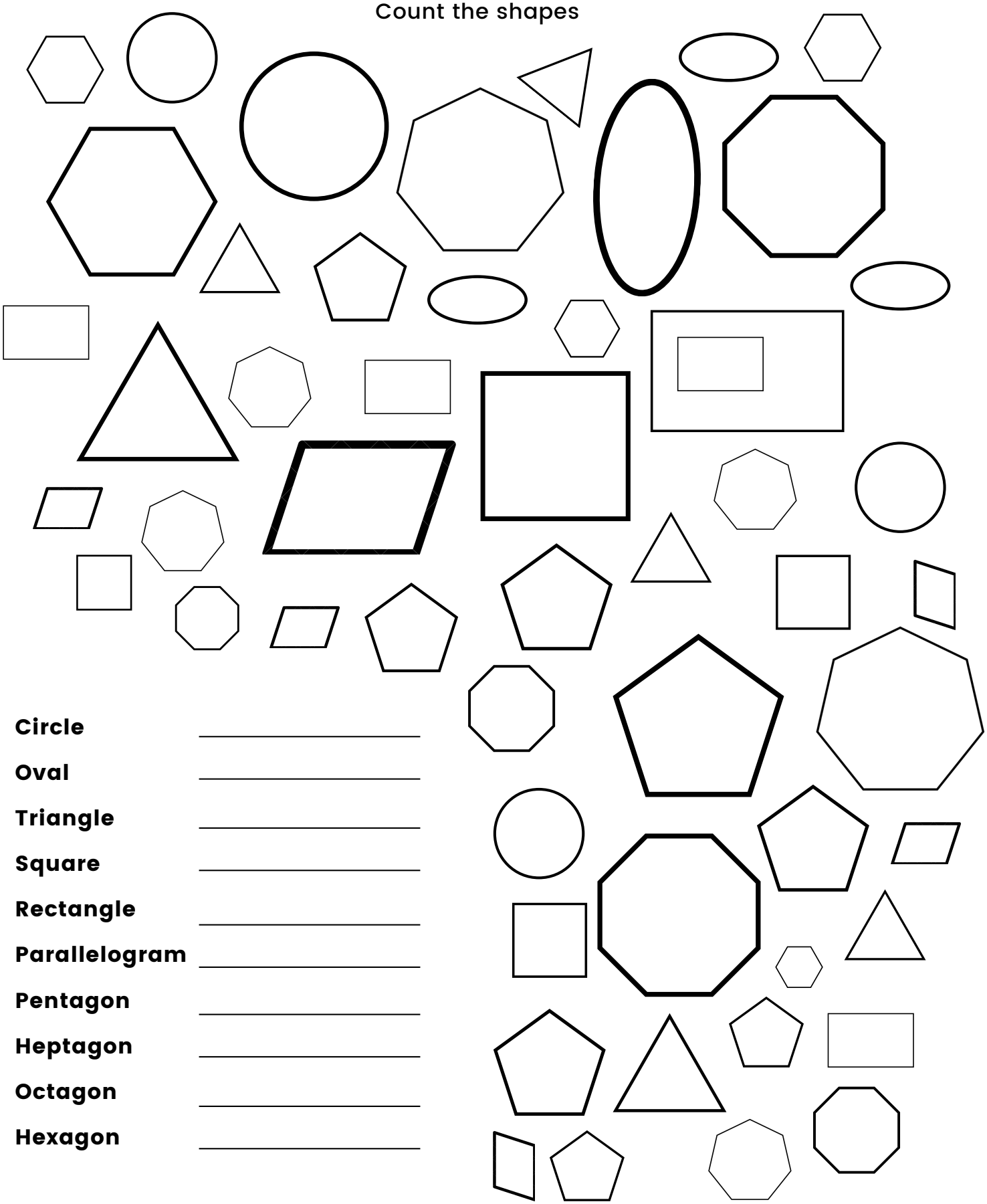

Count the shapes

Circle _____

Oval _____

Triangle _____

Square _____

Rectangle _____

Parallelogram _____

Pentagon _____

Heptagon _____

Octagon _____

Hexagon _____

SHAPES

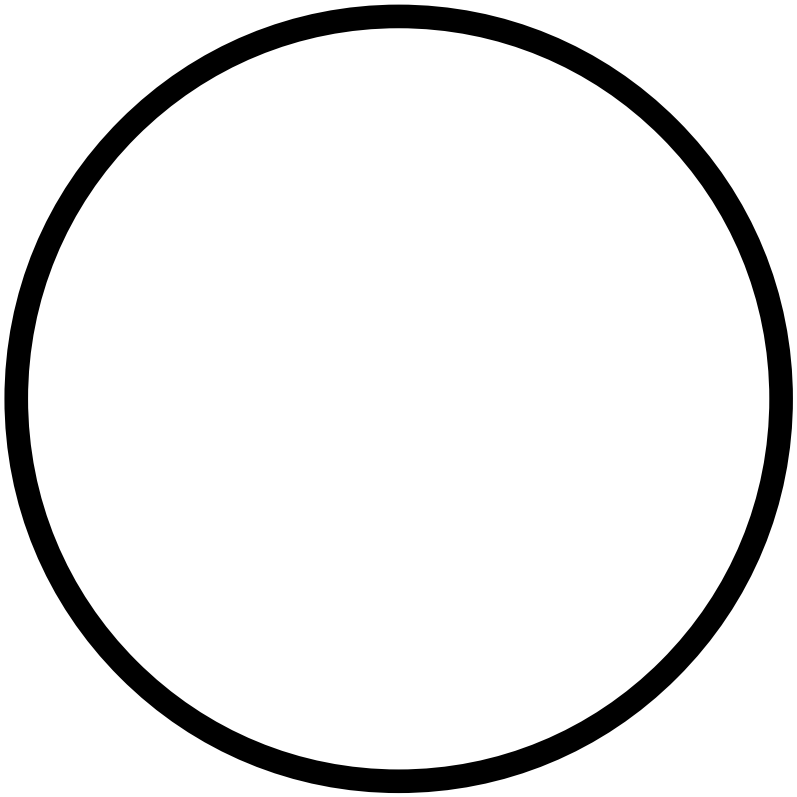

Name the shape and fill in how many sides and corners it has.
Then draw a picture around the shape below.

Shape Name:_____

Number of sides:_____ Number of corners:_____

SHAPES

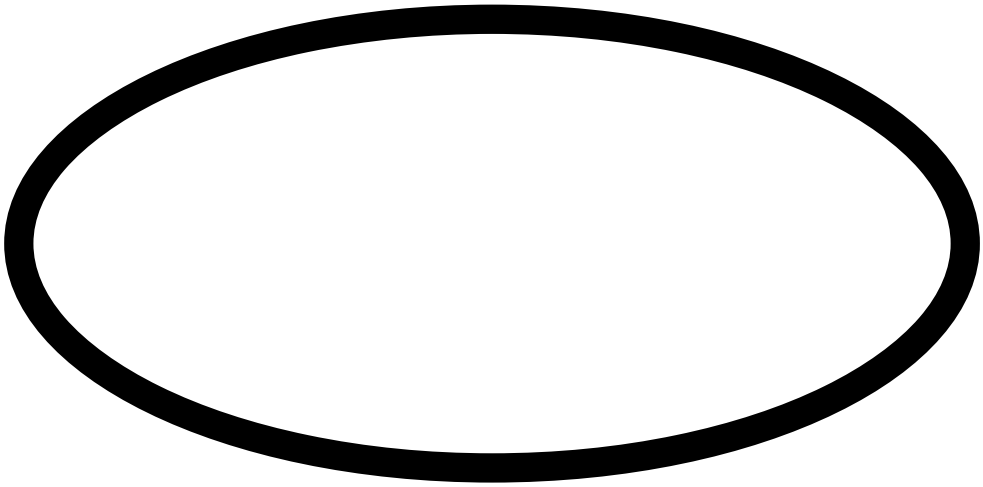

Name the shape and fill in how many sides and corners it has.
Then draw a picture around the shape below.

Shape Name:_____

Number of sides:_____ Number of corners:_____

SHAPES

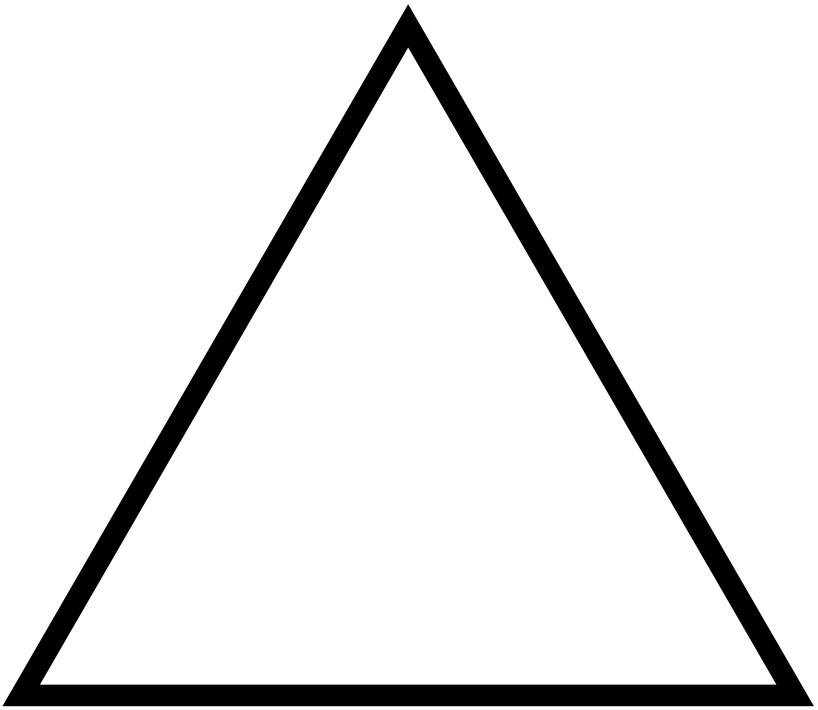

Name the shape and fill in how many sides and corners it has.
Then draw a picture around the shape below.

Shape Name:_____

Number of sides:_____ Number of corners:_____

SHAPES

Name the shape and fill in how many sides and corners it has.
Then draw a picture around the shape below.

Shape Name:_____

Number of sides:_____ Number of corners:_____

SHAPES

Name the shape and fill in how many sides and corners it has.
Then draw a picture around the shape below.

Shape Name:_____

Number of sides:_____ Number of corners:_____

SHAPES

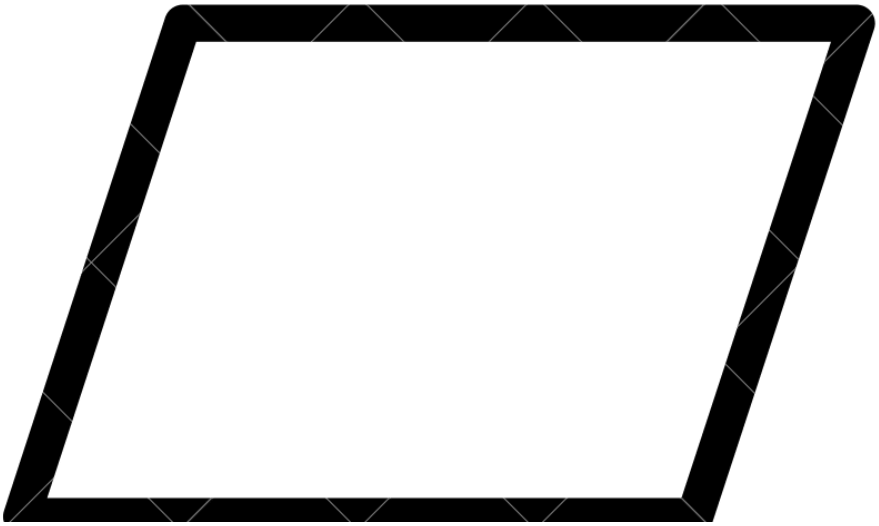

Name the shape and fill in how many sides and corners it has.
Then draw a picture around the shape below.

Shape Name:_____

Number of sides:_____ Number of corners:_____

SHAPES

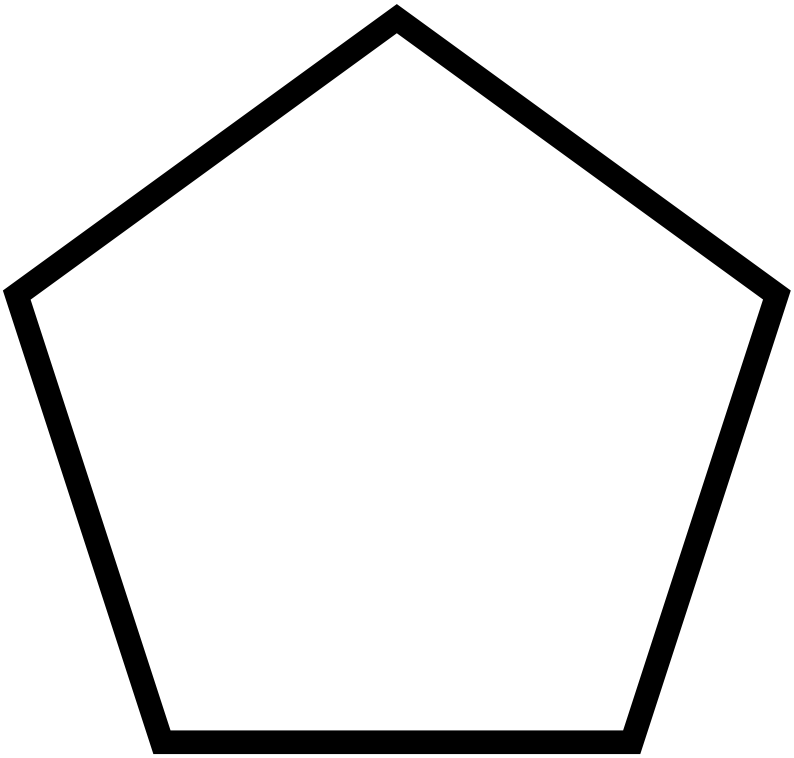

Name the shape and fill in how many sides and corners it has.
Then draw a picture around the shape below.

Shape Name:_____

Number of sides:_____ Number of corners:_____

SHAPES

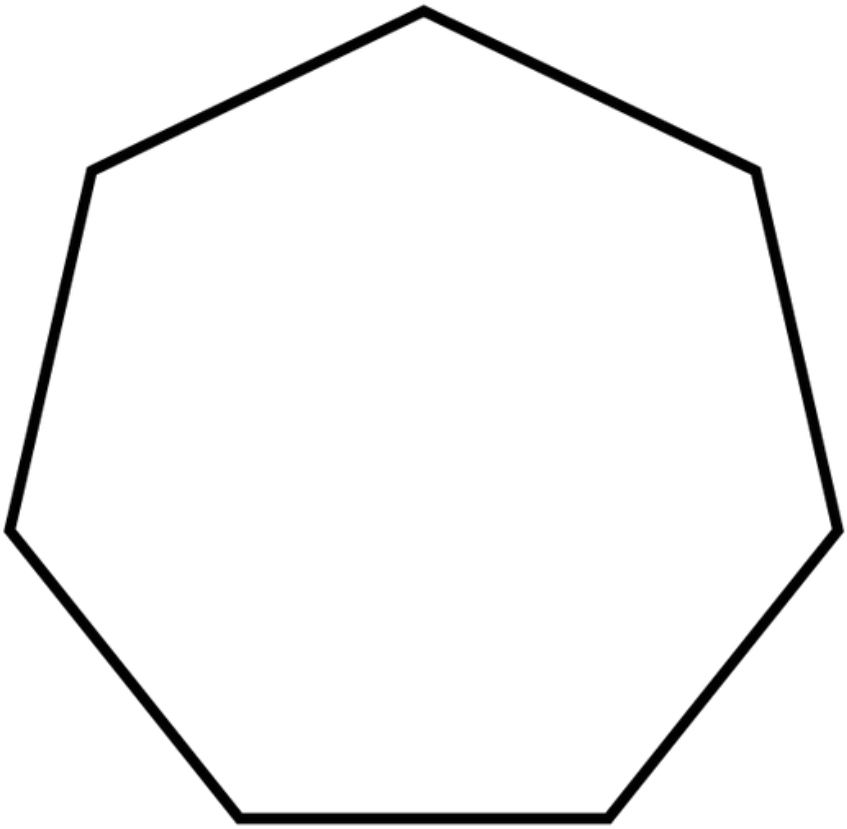

Name the shape and fill in how many sides and corners it has.
Then draw a picture around the shape below.

Shape Name:_____

Number of sides:_____ Number of corners:_____

SHAPES

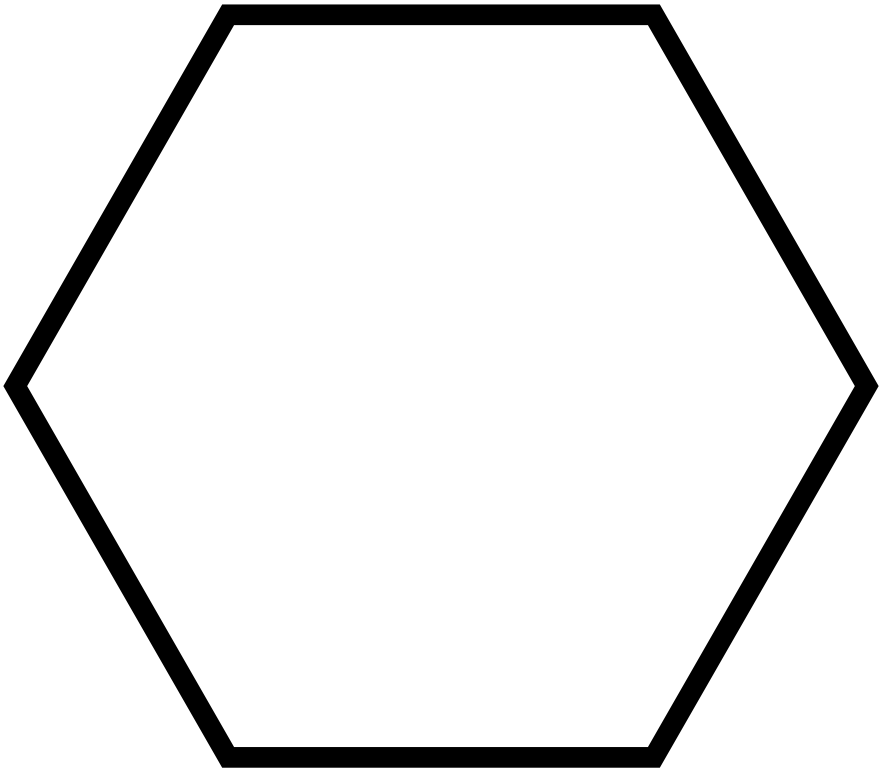

Name the shape and fill in how many sides and corners it has.
Then draw a picture around the shape below.

Shape Name:_____

Number of sides:_____ Number of corners:_____

SHAPES

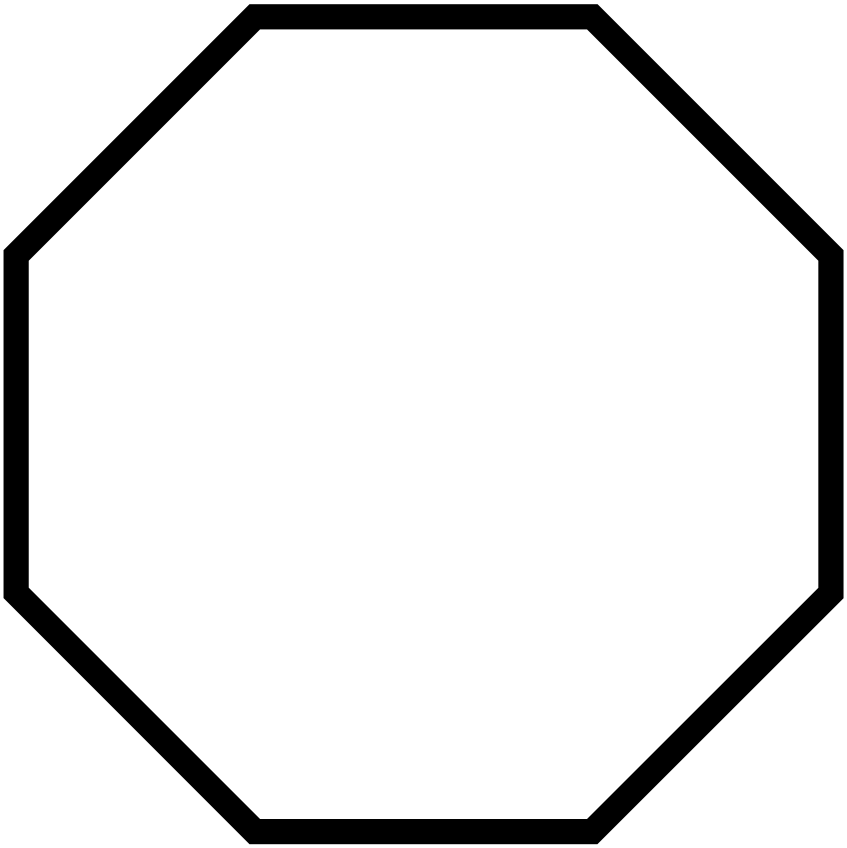

Name the shape and fill in how many sides and corners it has.
Then draw a picture around the shape below.

Shape Name:_____

Number of sides:_____ Number of corners:_____